Year 2 Homework

Tuesday 16th April 2024 (*to be handed in by Monday 22nd April 2024*)

Maths – In maths we have been finding fractions of a shape.

Either print or draw these shapes and shade in the fractions written underneath:

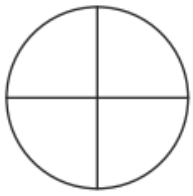 $\frac{1}{4}$	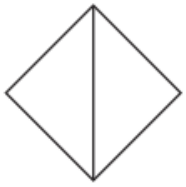 $\frac{1}{2}$	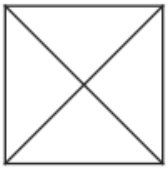 $\frac{1}{4}$	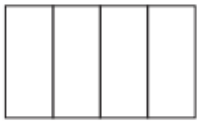 $\frac{3}{4}$	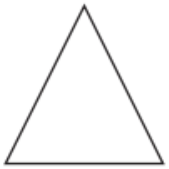 $\frac{1}{1}$
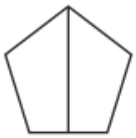 a half	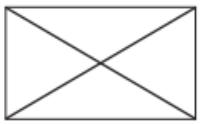 one quarter	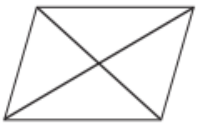 two quarters	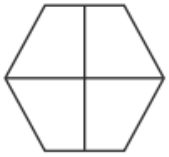 three quarters	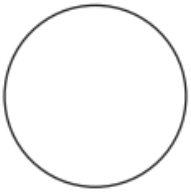 a whole
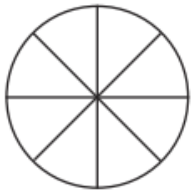 $\frac{3}{4}$	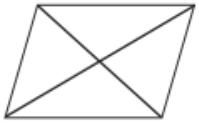 $\frac{1}{4}$	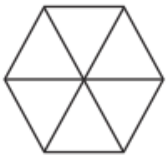 $\frac{1}{2}$	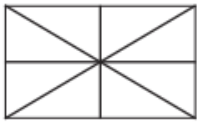 two halves	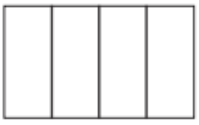 four quarters

Challenge: Try these questions below to stretch your thinking.

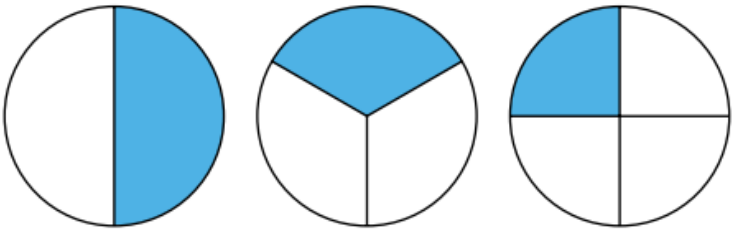

What fraction of each shape is shaded?

$\frac{\square}{\square}$ $\frac{\square}{\square}$ $\frac{\square}{\square}$

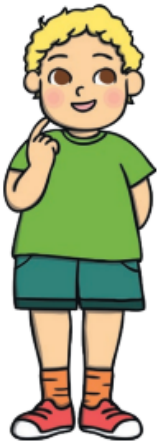

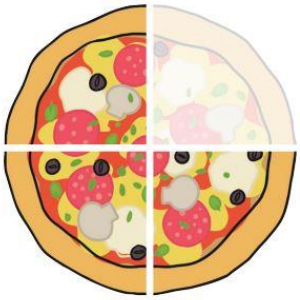

James is looking at these unit fractions of shapes.

When the denominator gets larger, the fraction gets smaller.

Do you agree?

Explain why, using the shapes.

$\frac{3}{4}$

Numerator

How many equal parts do you have?

Denominator

How many equal parts is the whole divided into?

Literacy – To recap grammar and punctuation, complete the following questions.

1. Add the correct punctuation on the end of these sentences. Pick either a question mark, exclamation mark or a full stop.

   What time do you go to bed

   James went swimming with his family

   How beautiful you look today

2. Place in this sentence where you think any commas should be:

   I bought some cheese vegetables and milk.

3. Correct this writing by adding capital letters and full stops:

yesterday i woke up very early on a tuesday morning first i had some breakfast with my sister lily

4. Add the missing verbs in the correct tense below:

Last week I _____ a cold. (catch)

Yesterday we _____ in my swimming pool. (swim)

Today I am _____ in a race. (run)

Next summer I _____ Spain. (visit)

An hour ago they _____ to the park. (go)

5. Add speech marks to these sentences:

Tom shouted I cannot wait to go on holiday! I am not feeling well, said Sally. My stomach.