History / geography term 3

1. Interview your parents and find out when they were born. What games did they play? What was school like? What clothes did they wear?	2. Interview your grandparents and find out when they were born. What games did they play? What was school like? What clothes did they wear?	3. Find a picture of a telephone from 1970's and draw it. How is it different to our mobile phones today?
4. Find a picture of a record player and draw it. How is it different to our Alexa's / digital radio?	5. Draw a family tree showing you, your siblings, parents and grandparents.	6. Draw clothes that your grandparents may have worn that are different today eg: shirts had very big collars, trousers were flared.

Literacy:

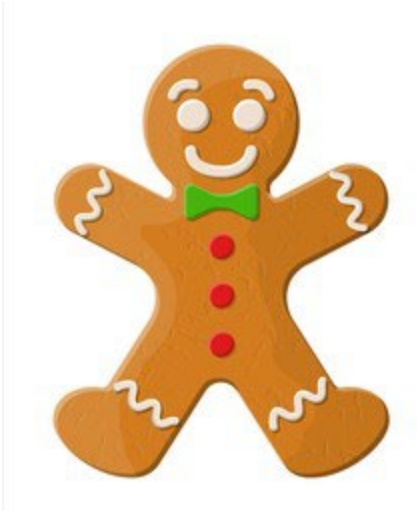

Draw the character – The Gingerbread Man' and describe him. Can you write a character decription using your adjectives.

Maths: Try the first problem. If you can do it, try the next!

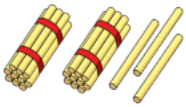

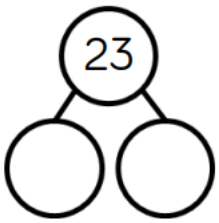

Count out 23 straws. How many bundles of 10 can you make?

There are ___ tens and ___ ones.

___ tens + ___ ones = 23

What number is represented in the grid?

Tens	Ones
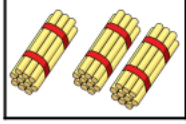	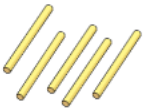

There are ___ tens and ___ ones.

___ tens + ___ ones = ___

Eva is counting from 38 to 24 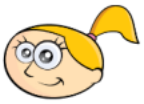

Will she say the number 39?
Will she say the number 29?
Will she say the number 19?

Explain how you know.

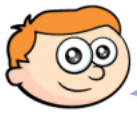

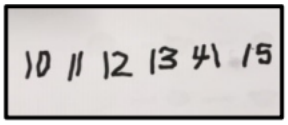

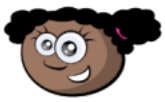

Ron and Whitney are counting.
Ron says:

43, 42, 41, 40, 41, 42

Whitney writes:

Can you spot their mistakes?