Acute, Obtuse and Right Angles

Look at these different angles:

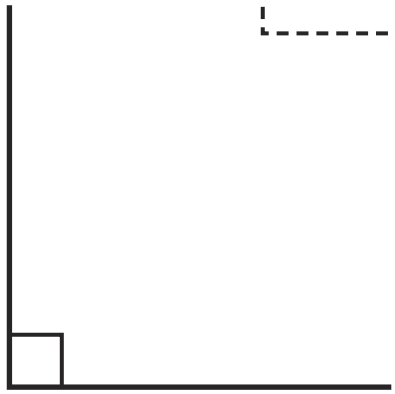

Right Angle

a square 90°.

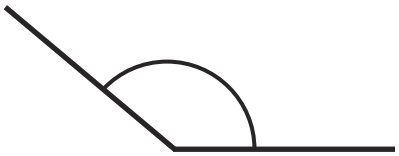

Obtuse Angle

is greater than a right angle.

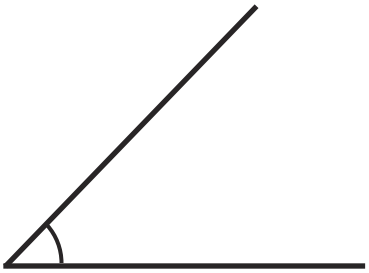

Acute Angle

is smaller than a right angle.

Write the type of angle:

1

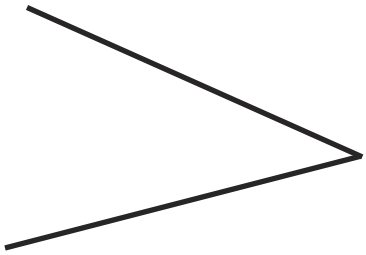

2

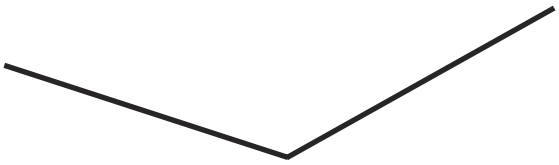

3

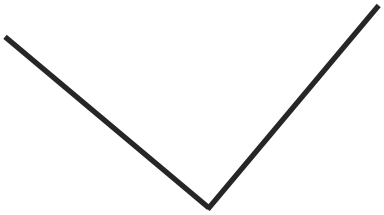

visit twinkl.com.au

4

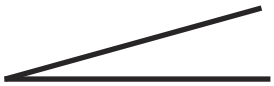

5

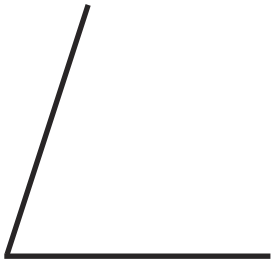

6

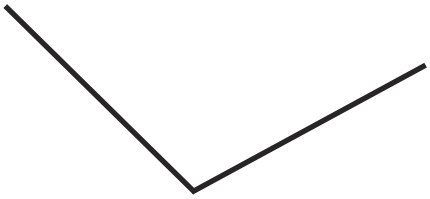

7

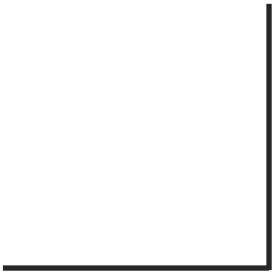

8

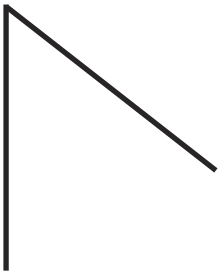

visit twinkl.com.au